Mathematik / Geometrie

Matheaufgaben für die 3. und 4. Klasse: Zirkelübungen

Zeichne die vorgegebenen Muster mit einem Zirkel nach:

1)

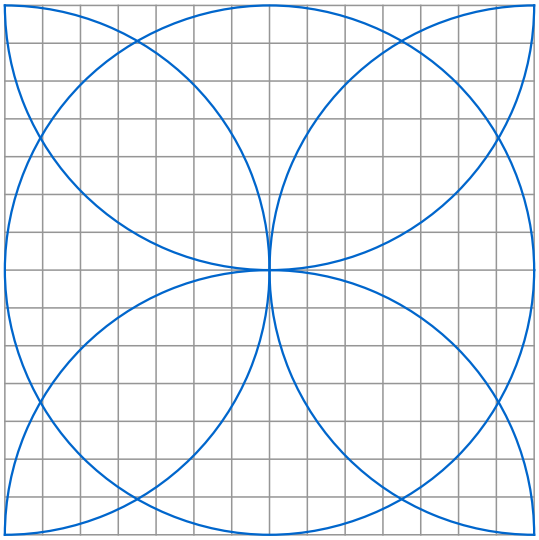

<=>

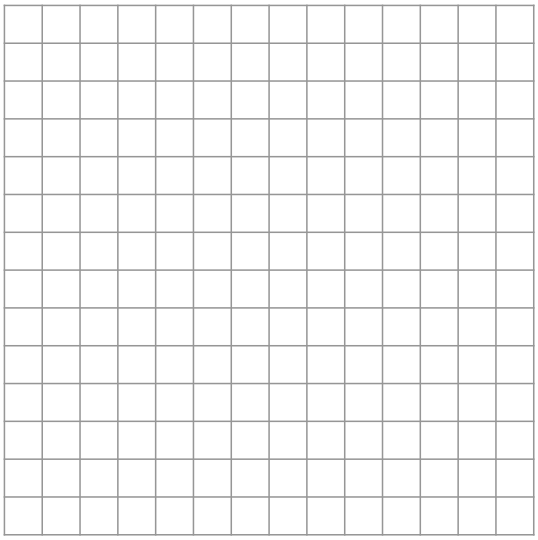

2)

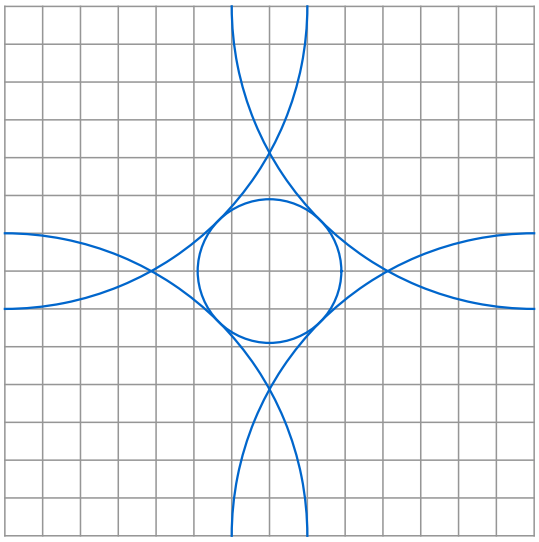

<=>

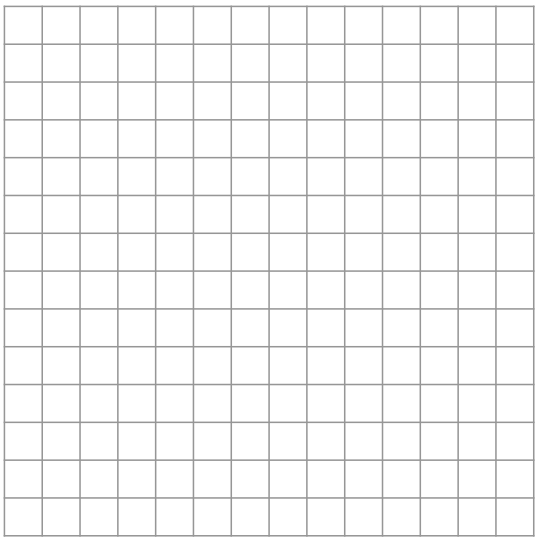

3)

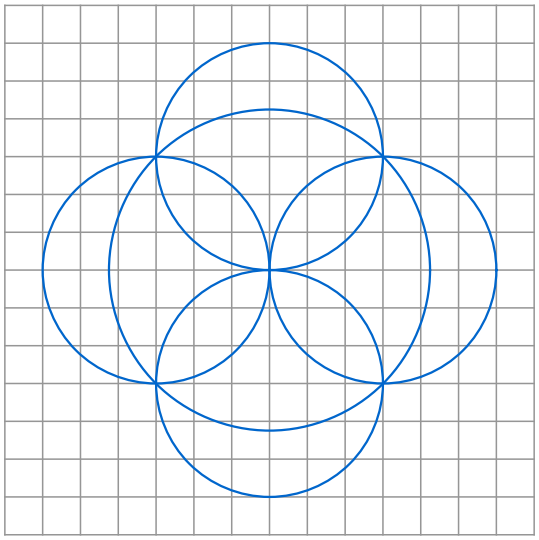

<=>

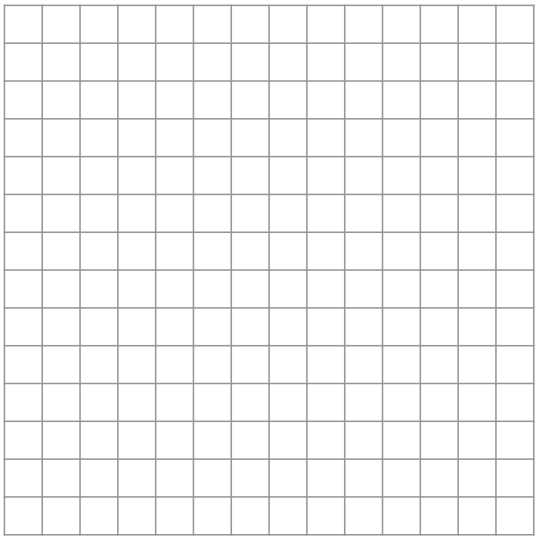

© www.Grundschulstoff.de => Übungsblätter + Unterrichtsmaterial